Algebra 1 Unit 2 Review Name: _____ Block: __

Write the reason for each step in solving the equation.

1.

Equation	Steps
$2(4x+30)=76$	Original Equation

2.

Equation	Steps
$7x - 9 = 54$	Original Equation

Solve for x.

3.

$$-5x-10=20$$

4.

$$\frac{1}{3}x+9=21$$

5.

$$\frac{1}{2}(x-7)=5$$

6.

$$\frac{x+1}{3}=-10$$

Rewrite each equation in terms of the indicated (letter).

7. (h)

$$V=\pi r^2 h$$

8. (c)

$$A=\frac{a+b+c}{3}$$

9. (w)

$$P=2L+2W$$

10. (h)

$$V=\frac{1}{3}Bh$$

Solve for x.

11.

$$\frac{4}{3}(6x+9) < 4$$

12.

$$-2\left(\frac{1}{4}x+2\right) \geq 5$$

13.

$$-2 < x-3 < 5$$

14.

$$-10 < 3x+2 \leq 8$$

15.

$$x-5 \geq -2 \; OR \; x-5 \leq -6$$

16.

$$4x-1 < 15 \; OR \; 8x \geq 48$$

Write an equation and solve.

17. A rectangle is 12m longer than it is wide. Its perimeter is 68m. Find its length and width.

18. Find three consecutive integers such that the sum of twice the smallest and 3 times the largest is 127.

19. Find two consecutive even integers such that the sum of the larger and twice the smaller is 62.

20. There are three quizzes in Unit 1 before the test. A student received grades of 75 and 81 on the first two quizzes. What grade must the student earn on the last quiz to get an average of no less than 80 before the test?

21. Alex has twice as much money as Jennifer. Jennifer has $6 less than Shannon. Together they have $54 dollars. How much money does each girl have?

22. Gary makes $12 per hour raking leaves plus a flat fee of $10 for the bags that will hold the leaves. How many hours does he have to have saved over $200.

Determine if the following is a function or relation.

23.

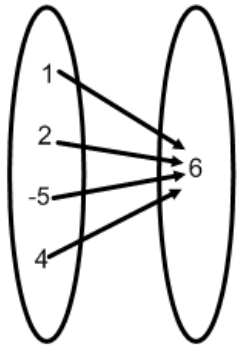

24.

{(4,9), (-8,7), (-4,2), (8,5)}

25.

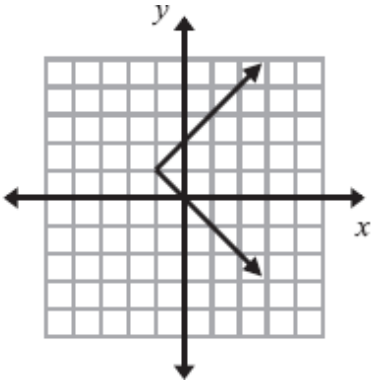

Evaluate the following expressions given the functions below.

$g(x) = -3x + 1$ $f(x) = x^2 + 7$ $h(x) = \frac{12}{x}$ $j(x) = 2x + 9$

26. $g(10)$	27. $f(-3)$	28. $h(-2)$
29. $Find\ x\ if\ g(x) = 16$	30. $h(2) + g(1)$	31. $3 \cdot j(x)$
32. $f(j(x))$	33. f(2) 34. f(-5)	

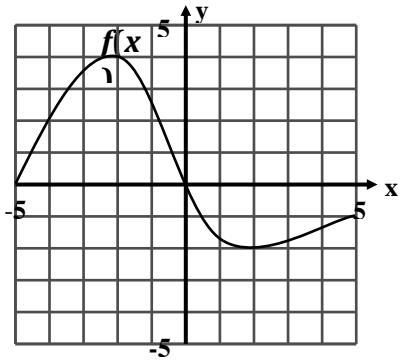

Write each equation in slope intercept form. Then graph the line.

35.

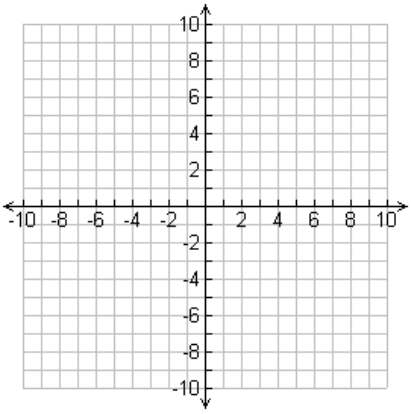

$2x + y = 4$

36.

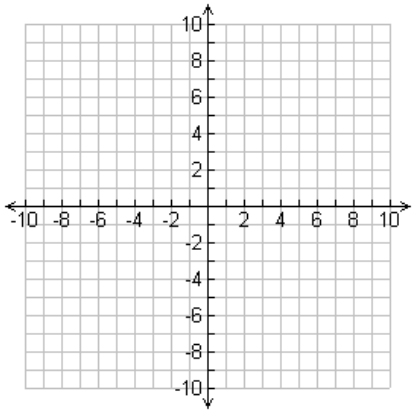

$2x + 3y = 6$

Find the slope.

37. $(5,0), and (8,4)$

38. $(1,-6), and (9,-6)$

Write an equation given two points

39. $(-1,2), (3,4)$

40. $(3,9), (0,3)$

Write an equation given a point and the slope

41. $through: (7,0), slope = 3$

42. $through: (-4,12), slope = -\frac{1}{3}$

Write an equation given a graph

43.

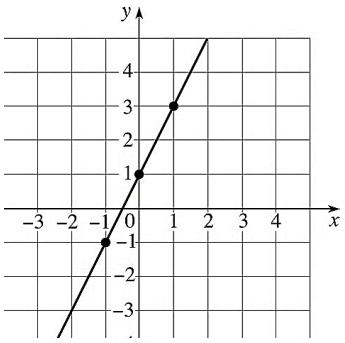

44.

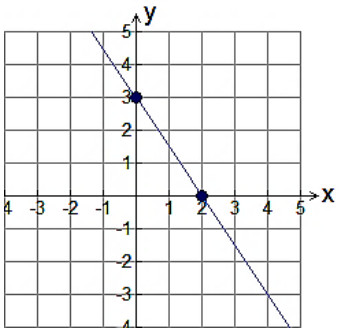

Determine the following key features based on the situtation and the graph.

45.

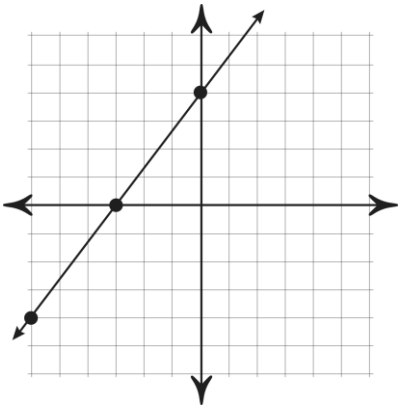

Domain: _____ Range: _____

x-intercept: _____ y- intercept: _____

Interval of increase/decrease: _____

End behavior: x→_____, y→ _____

x→ _____, y→_____